CIÊNCIAS

1º ANO
Prof. Rebeca Mendes

Lista: **49**

Data: 02 / 12 /2020

Aluno (a): Nº

1.

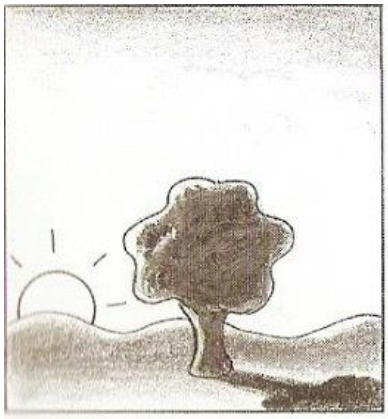

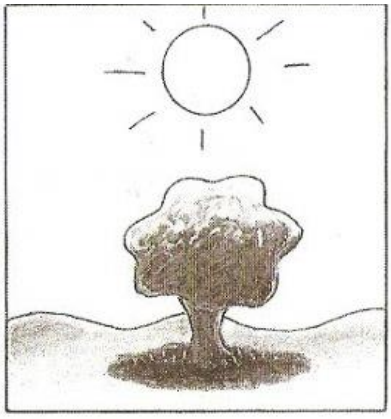

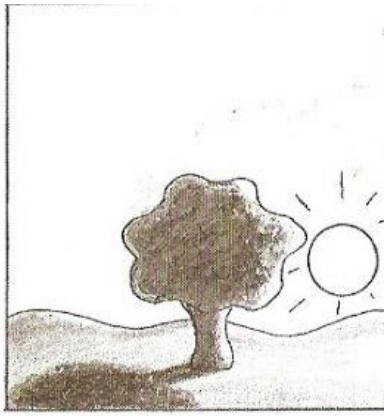

Observe as imagens e marque um X em que posição se encontra o sol:

( ) Crepúsculo
( ) Aurora
( ) Meio dia

( ) Crepúsculo
( ) Aurora
( ) Meio dia

( ) Crepúsculo
( ) Aurora
( ) Meio dia

2.

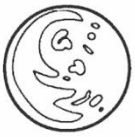

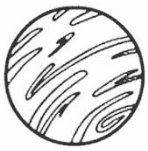

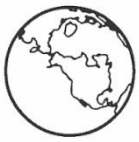

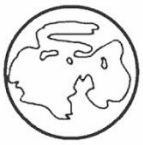

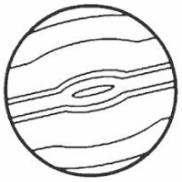

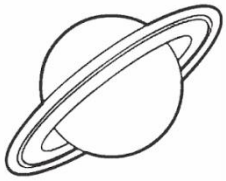

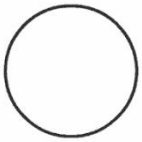

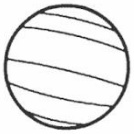

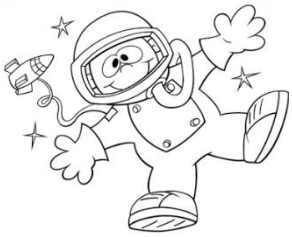

Escreva o nome dos planetas que fazem parte do sistema solar e pinte:

3. O que significam as imagens abaixo:

a)	b)	c)	d)
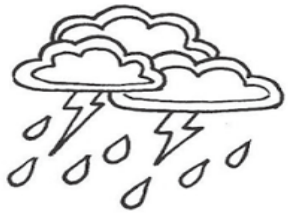	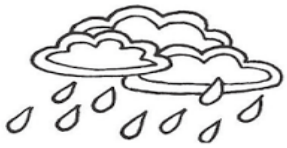	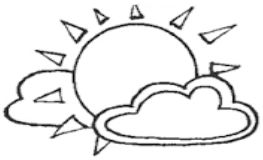	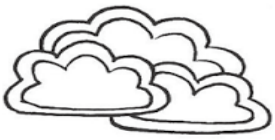

e)	f)
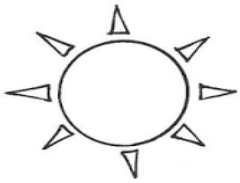	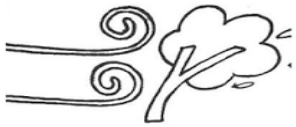

4.

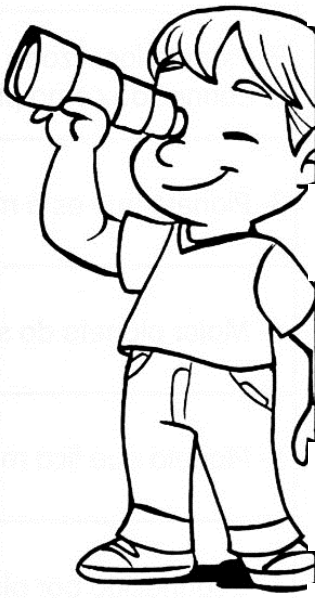

Agora, encontre no caça palavras os planetas que fazem parte do Sistema Solar.

S	G	V	F	R	T	U	P	D	F	G	H	J	L
C	H	G	E	T	Y	S	A	T	U	R	N	O	S
R	T	N	D	P	J	H	T	S	D	R	T	N	M
R	M	E	R	C	Ú	R	I	O	Y	H	G	U	B
S	G	T	V	J	P	K	T	N	X	V	S	R	T
F	G	U	B	F	I	T	U	P	V	F	K	A	J
M	N	N	P	M	T	V	K	N	L	P	L	N	M
A	M	O	Q	W	E	T	Q	H	R	T	U	O	J
R	G	H	J	T	R	I	L	U	T	U	P	L	S
T	Q	I	P	B	F	G	H	J	D	R	T	L	M
E	G	V	F	V	Ê	N	U	S	F	G	H	J	L
W	F	H	F	J	I	K	T	N	X	U	P	L	S
F	B	X	I	Z	R	F	G	T	E	R	R	A	L
Z	Q	R	L	S	G	V	F	B	F	G	H	J	L
V	B	H	P	L	U	T	Ã	O	H	J	L	Q	V