Matemática

Lista: **108**

Infantil I e II
Professora: Mayara

Data: 27 / 11 / 2020

Aluno (a): **Nº**

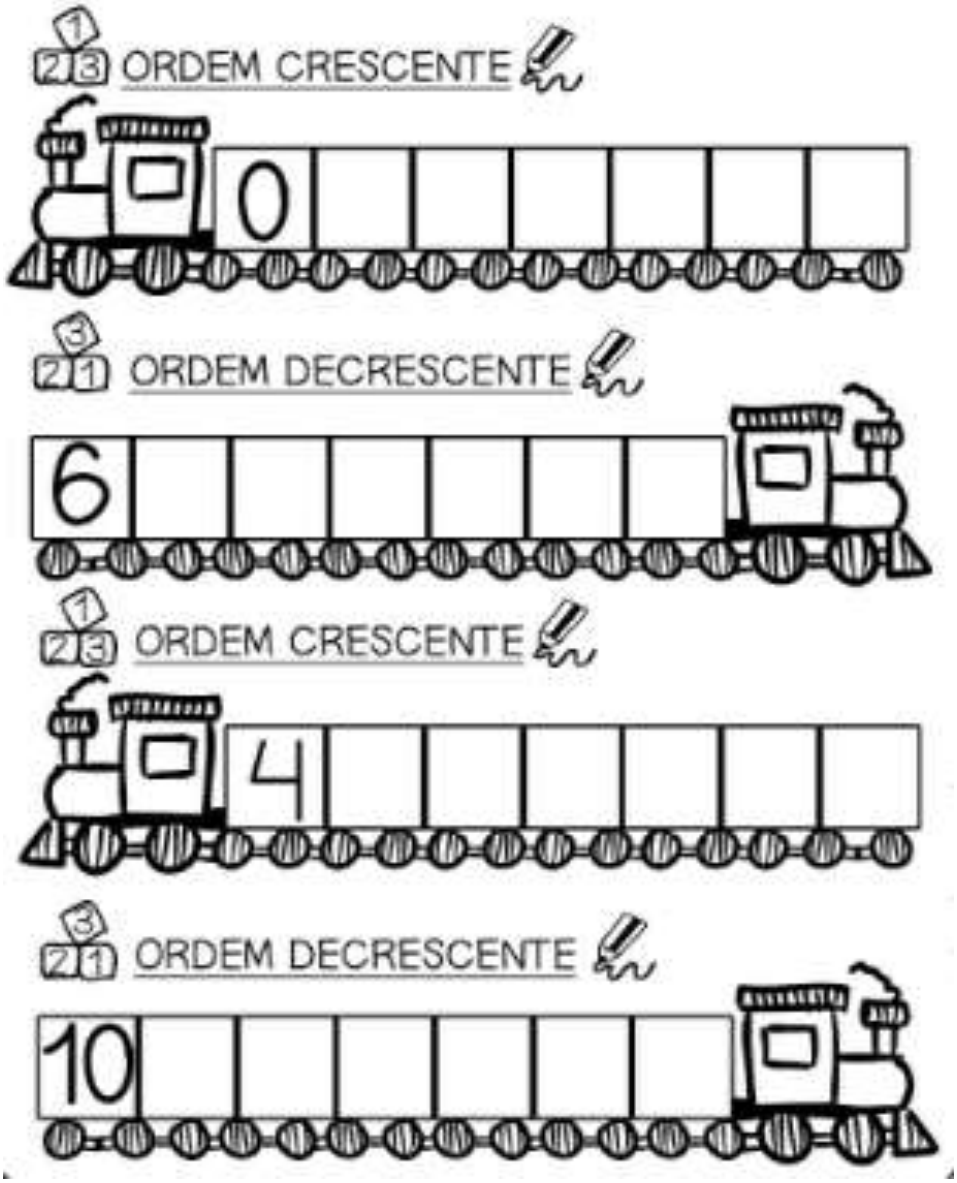

Tofurinha, complete os vagões do trenzinho usando os números na ordem crescente e decrescente.