Matemática

2º ANO
Professora: Sheila

Lista: 73

Data: 16 / 11 / 2020

Aluno (a): Nº

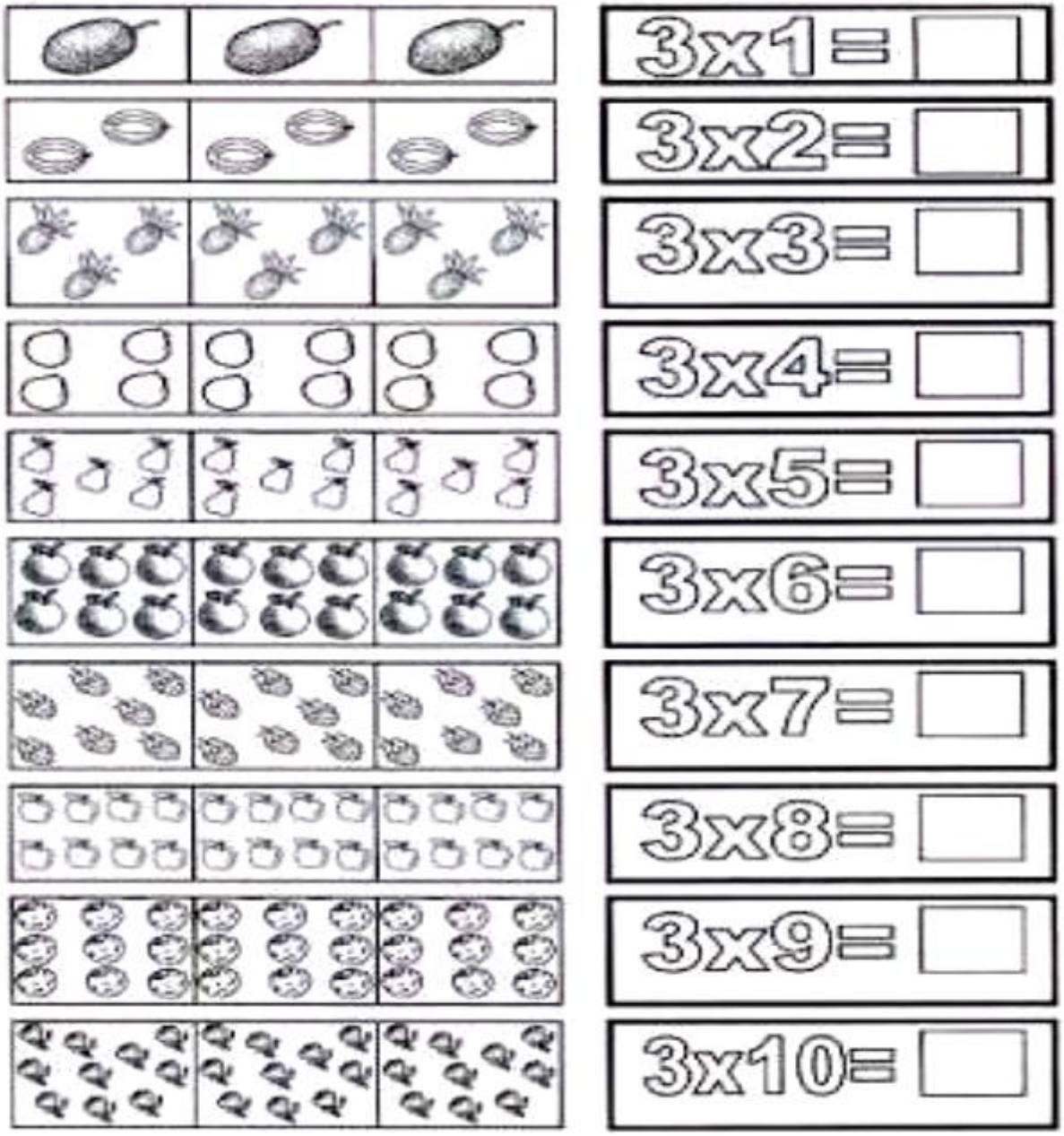

Vamos construir agora a tabuada do 3:

TABUADA ILUSTRADA

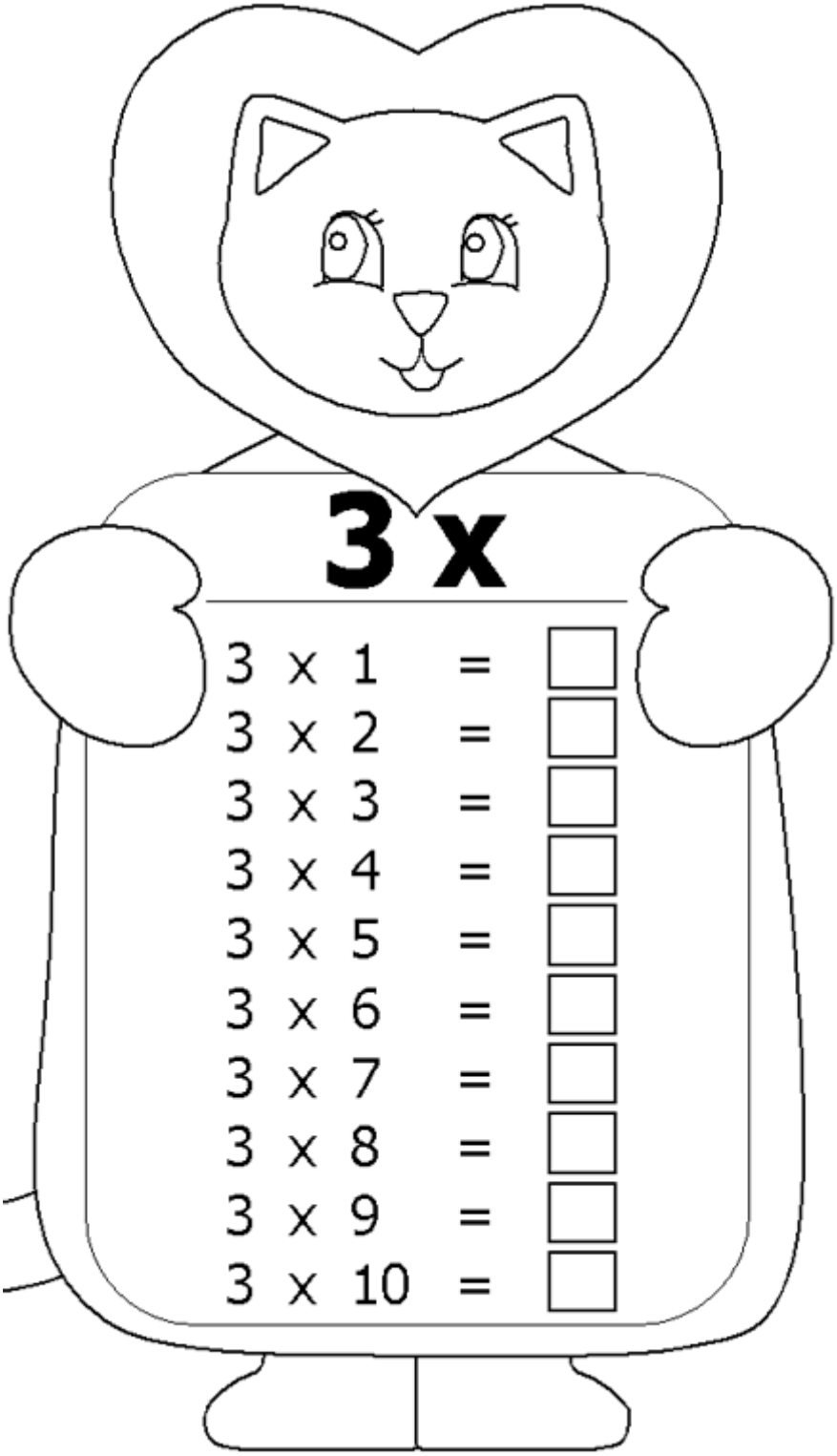

Continue exercitando sua mente:

PARA CASA

Estude a tabuada de multiplicação de 2 e 3 para o campeonato que vamos fazer em sala.