Matemática

Lista: **36**

Infantil I e II
Professoras: Fernanda e Mayara

Data: 25 / 05 / 2020

Aluno (a): **Nº**

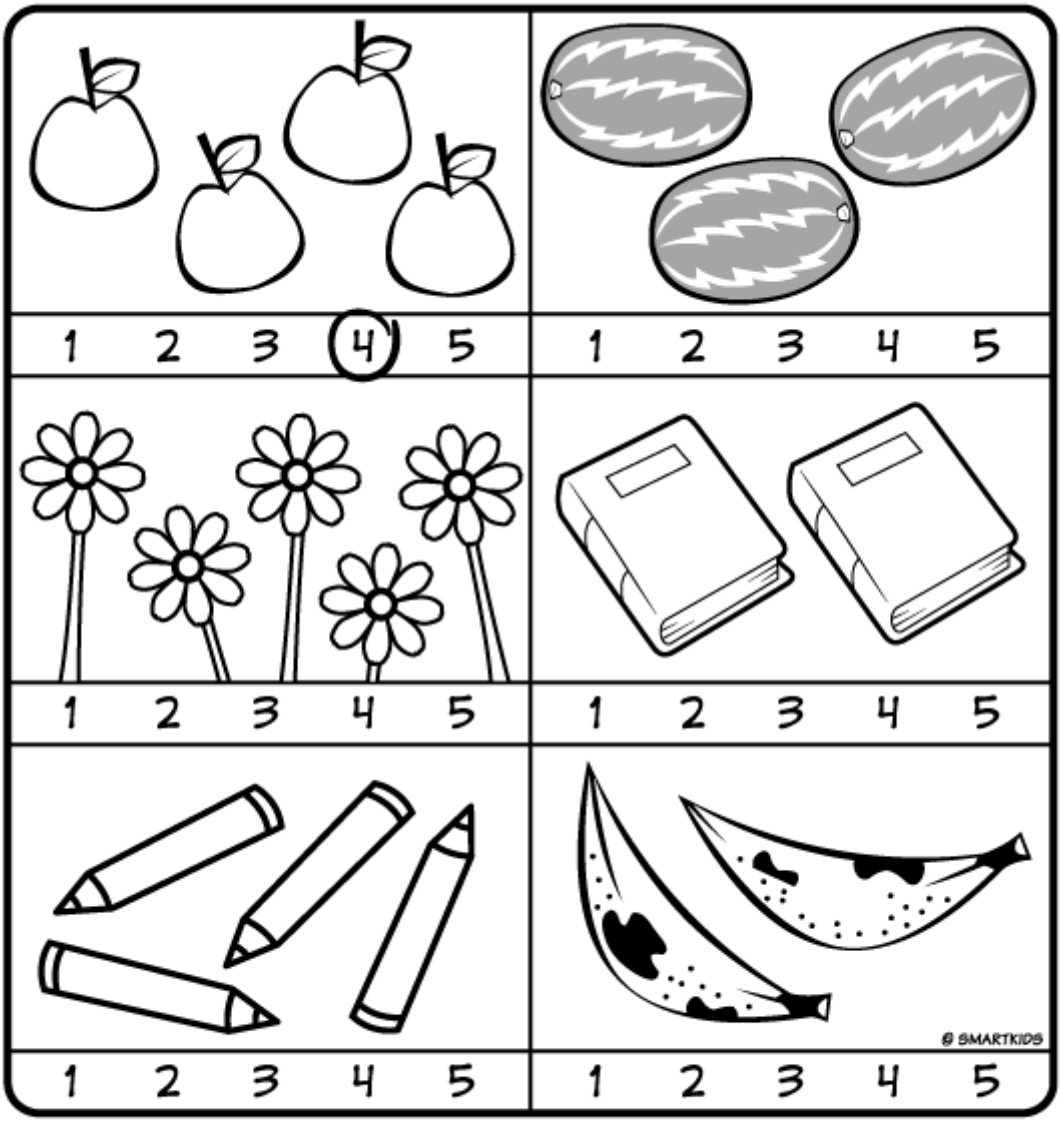

Conte os elementos de cada figura e circule o número correspondente na linha abaixo.