1) Complete com as palavras certas:

Este é o planeta _____.

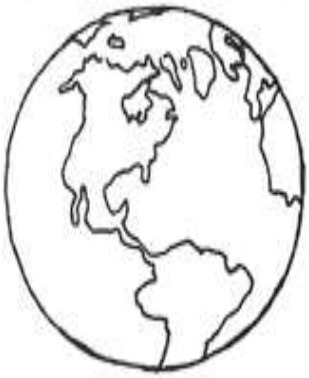

O planeta Terra pertence ao _____ solar.

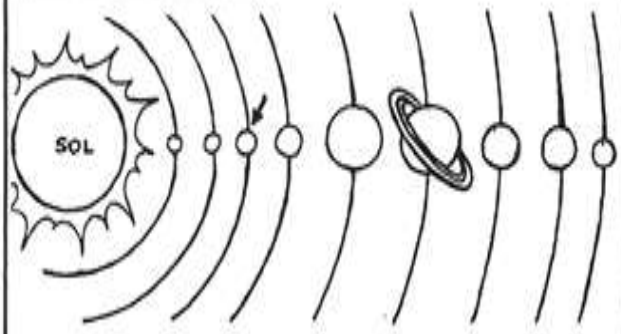

A Terra gira em torno de si mesma, é o movimento de _____

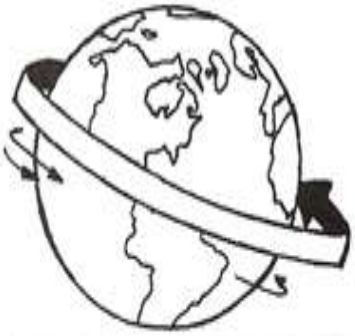

A Terra gira ao redor do Sol, é o movimento de _____

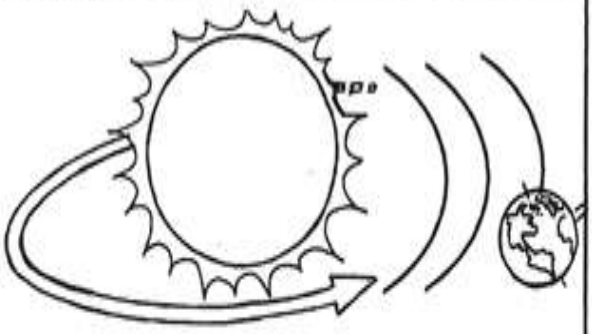

O Sistema Solar é formado por _____ planetas.

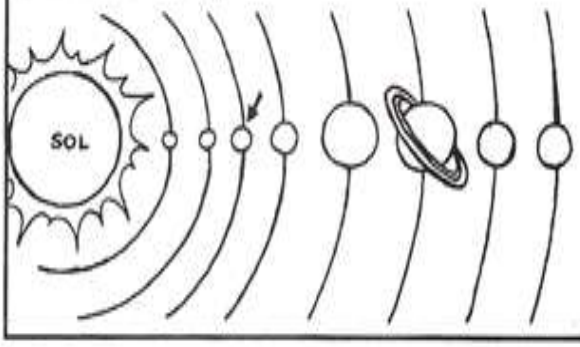

O _____ é o centro do Sistema Solar.

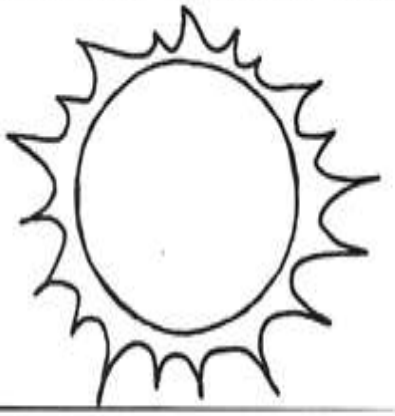

2)

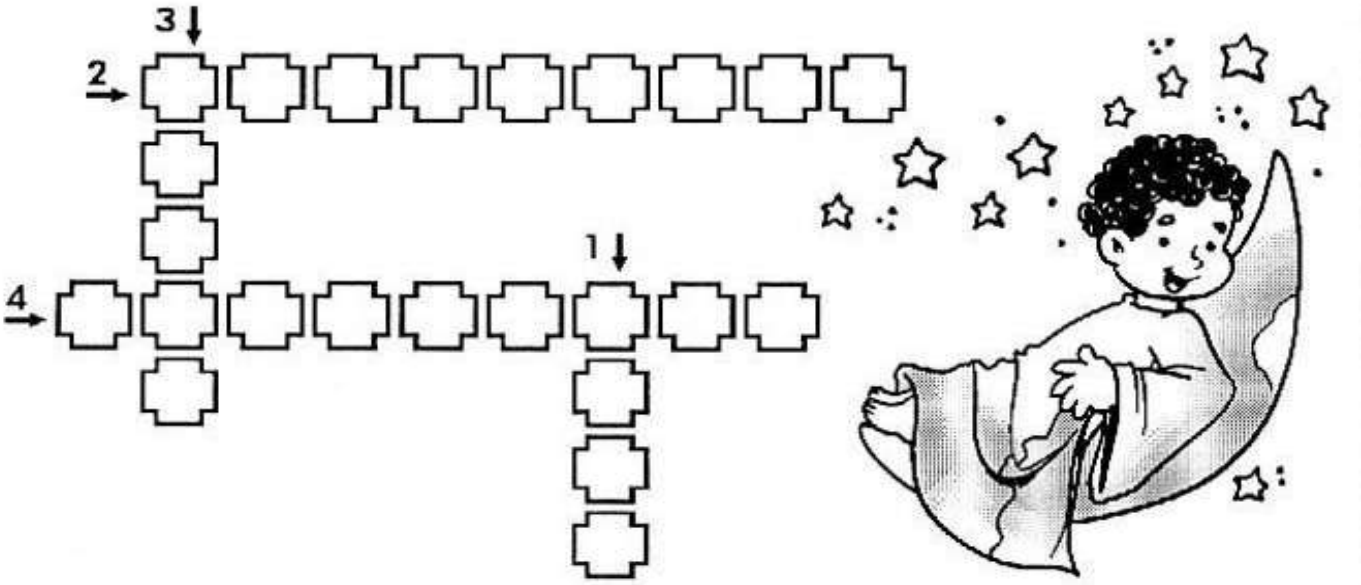

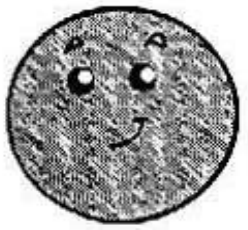

Agora observe as fases da Lua e complete a cruzadinha com o nome de cada uma delas.

1 _____

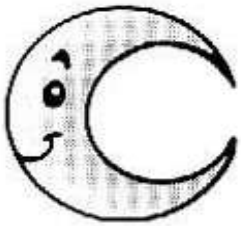

2 _____

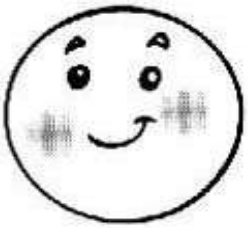

3 _____

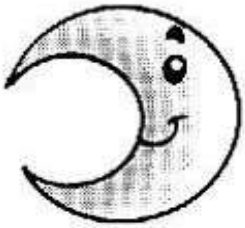

4 _____

3) Dê o significado dos termos nascente e poente do sol:

a) **Nascente:** _____

_____

_____

b) **Poente:** _____

_____

_____