


Aluno (a): _____

















Nº _____

Para casa

1. Cubra os pontilhados dos números e complete com os números que estão entre:



2. Conte e escreva o numeral que indica a quantidade de elementos no círculo ao lado.

3. Pra você se divertir!!! Siga os números na sequência e forme a figura. Pinte bem bonito!!!

